Name: _____

HEROES TUITION

October Homework
Maths
Bronze

Please return this booklet to you Maths teacher by the end of the month. All answers will be sent to your parents or guardians, so please ensure it is marked before handing it in.

Heroes Tuition Centre - Homework

Name:_____ Bronze

1st October

$48 \div 2$

7×4

Oldest	Age
Lobster	153 years
Koi	226 years
Dog	29 years

Write the animals in order of the oldest ages. Start with the oldest.

Work out the total number of years lived by the oldest lobster and oldest dog.

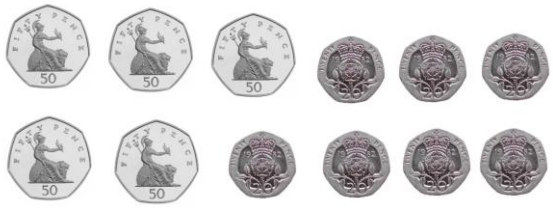

Write down the total value of these coins

Heroes Tuition Centre - Homework

Name:_____ Bronze

2nd October

$\frac{1}{2}$ of 50

$735 + 200$

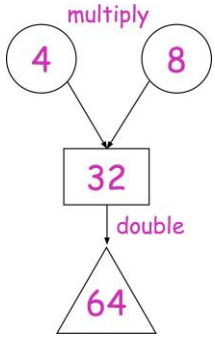

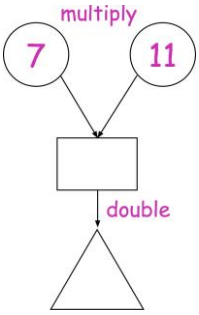

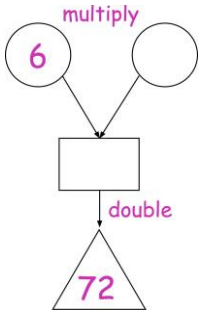

In the diagram, the numbers in the circles are multiplied together to make the number in the rectangle.

The number in the triangle is double the number in the rectangle

Complete the two diagrams below

Rosie has 75p.

She has exactly 4 coins.

What coins does she have?

Heroes Tuition Centre - Homework

Name:_____ Bronze

3rd October

Double 26

$5 \times 2 \times 8$

Leonie has 45 pencils.

She shares them equally between 5 friends.

How many pencils does each friend get?

Jack likes tea, but not coffee.

Harry likes coffee and tea.

Tom likes coffee, but not tea.

Ian does not like tea or coffee.

Write the children's names in the correct place.

	likes tea	does not like tea
likes coffee		
does not like coffee		

Heroes Tuition Centre - Homework

Name:_____ Bronze

4th October

7×7

$\frac{1}{3}$ of $\square = 12$

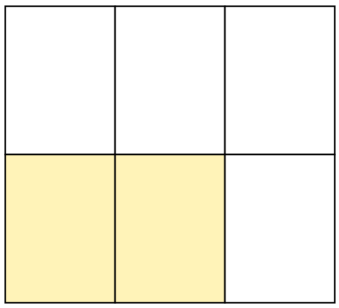

What fraction of the shape is shaded?

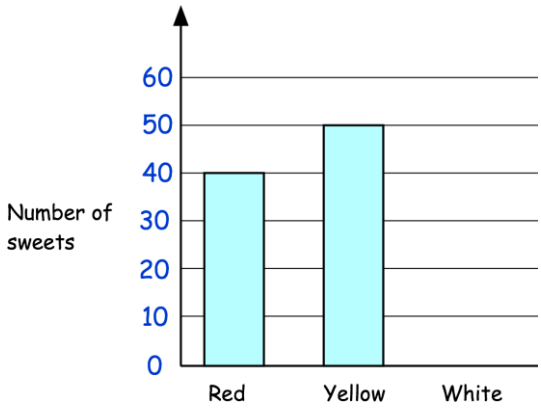

There are 100 sweets in a bag.

The sweets are red, yellow or white.

How many white sweets are there in the bag?

Complete the bar chart

Heroes Tuition Centre - Homework

Name:_____ Bronze

5th October

$15 + 48$

16×4

William needs 30 apples.

He buys 7 trays of apples.
Each tray has 4 apples.

Does William have enough apples?

Complete the tally chart

D E F C D D E

D F C C D F D

Letter	Tally	Frequency
C		
D		
E		
F		

1 2 3 4 5 6

Use **four** of the cards to make this subtraction correct.

☐ ☐ - ☐ ☐ = 5

Heroes Tuition Centre - Homework

Name:_____ Bronze

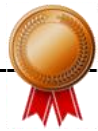

6th October

$27 + 46$

$700 - 35$

How many days are there in three weeks?

Town	Temperature, °C
Basildon	13°C
Huddersfield	18°C
Swindon	16°C
Telford	9°C

Which city had the warmest temperature?

What is the difference in temperature between Telford and Swindon?

The temperature in Blackpool is 8°C hotter than in Swindon.

What is the temperature in Blackpool?

Heroes Tuition Centre - Homework

Name:_____ Bronze

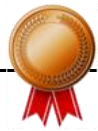

7th October

$61 + 17 + 13$

$454 - 6$

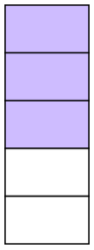

What fraction of this shape is shaded?

Three identical blocks are placed in a row.

Find the length of one block.

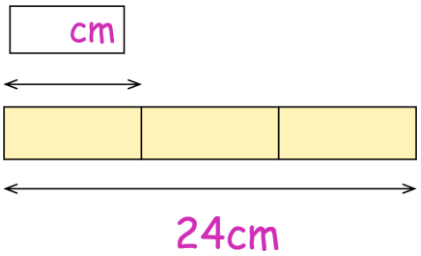

Find the two missing numbers

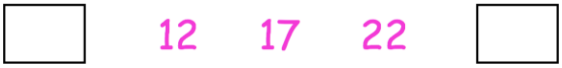

Heroes Tuition Centre - Homework

Name:_____ Bronze

8th October

$4 + 24 = 2 \times \square$	40×5
Find the number halfway between 6 and 12	6 $\square$ 12
A rectangle has exactly 3 right angles True / False	A triangle cannot have 2 right angles True / False
Draw a horizontal line	Draw a vertical line

Heroes Tuition Centre - Homework

Name:_____ Bronze

9th October

$8 \times 3 \times 2$

$2{,}000 - 10$

Draw a hexagon

The numbers in the rectangles are equal to the sum of the numbers in the two circles next to it.

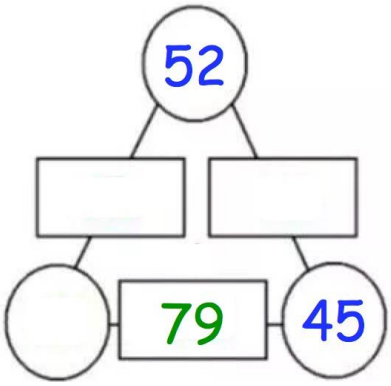

Find the missing numbers

Heroes Tuition Centre - Homework

Name:_____ Bronze

10th October

100×10

$54\text{cm} + 13\text{cm}$

cm

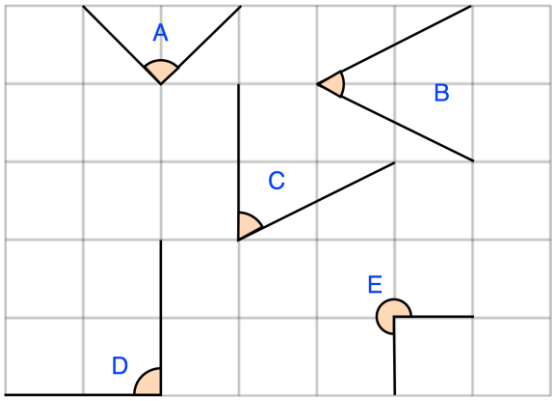

Write down the letters of any right angles

Which angle is the largest?

Work out 120 + 90.

Write your answer in words.

Heroes Tuition Centre - Homework

Name:_____ Bronze

11th October

$60 + 190$

$161 - 17$

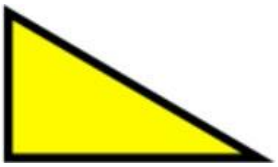

Name this shape

Planet	Length of the Day
Earth	
Jupiter	9 hours
Saturn	10 hours
Neptune	15 hours

What is the length of a day on Earth?

How much longer is a day on Earth than it is on Jupiter?

Heroes Tuition Centre - Homework

Name:_____ Bronze

12th October

$3\overline{)24}$	$4 \times 2 \times 9$
Circle the letters of the letters with parallel lines	E N S T Y
What number is the arrow pointing to?	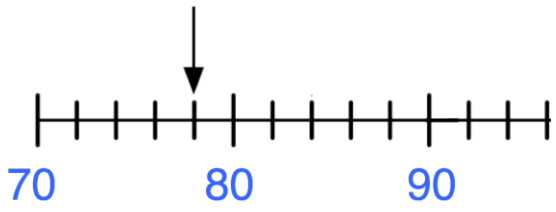
Samuel has 210 Lego blocks. He loses 33 Lego blocks. How many does he have left?	

Heroes Tuition Centre - Homework

Name:_____ Bronze

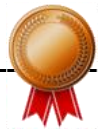

13th October

$$\begin{array}{r} 3\ 9 \\ +\ 3\ 2 \\ \hline \end{array}$$

17×3

Draw a 4 centimetre line

Harvey has three sisters, Donna, Rachel and Amelia.

Harvey is 3 years older than Donna.
Donna is 7 years older than Rachel.
Rachel is 2 years older than Amelia.

Amelia is 5 years old.

How old is Harvey?

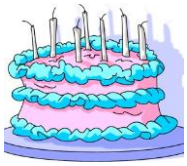

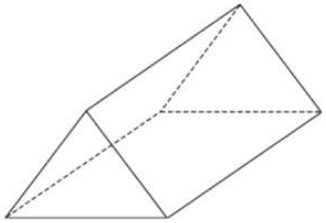

How many faces does a triangular prism have?

Heroes Tuition Centre - Homework

Name:_____ Bronze

14th October

9×0

$26 + 15 - 19$

Find the missing number

$$\begin{array}{r} 4\ 6 \\ +\ \square\ 7 \\ \hline 6\ 3 \end{array}$$

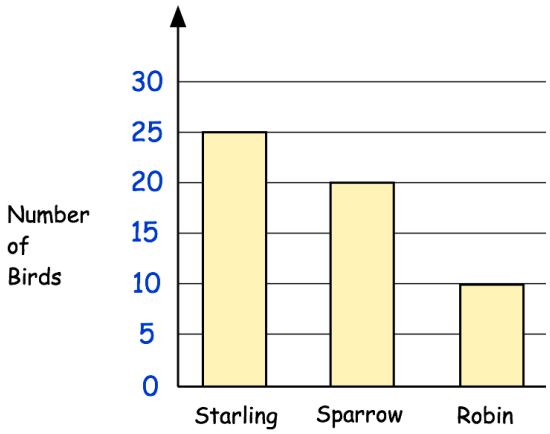

How many more Starlings than Robins were there?

How many birds were seen in total?

Heroes Tuition Centre - Homework

Name:_____ Bronze

15th October

$200 - 40$

$$\begin{array}{r} 13 \\ \times \quad 5 \\ \hline \end{array}$$

100 is 75 more than 25

130 is 75 more than

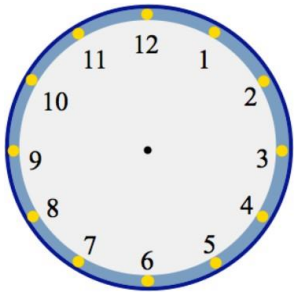

Show the time **twenty past eight** on the clock

Write the number **512** in words

Heroes Tuition Centre - Homework

Name:_____ Bronze

16th October

30×50

$$\begin{array}{r} 5\ 1 \\ -\ 3\ 3 \\ \hline \end{array}$$

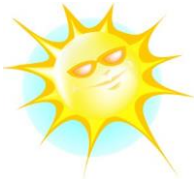

It is 7 weeks and 5 days until Max goes on holiday.

How many days is it until Max goes on holiday?

Write three more numbers in this diagram so that the numbers in each row and column add up to 150.

30	100	
50		80
70	30	

Heroes Tuition Centre - Homework

Name:_____ Bronze

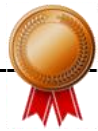

17th October

$24 \div 8$	$303 + 7$
A piece of cake costs £1.70 A drink costs 65p Work out the total cost	
Circle the shape with 5 vertices	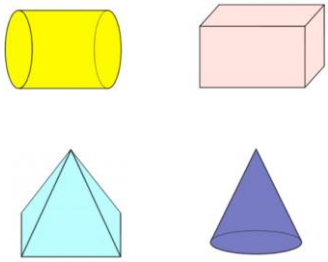
Write 4 in Roman Numerals	

Heroes Tuition Centre - Homework

Name:_____ Bronze

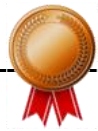

18th October

$600 - 80$	3×18
Draw a semi-circle	
Jenny has 14 stickers. Lucy has 17 stickers. Harriett has 32 stickers. They put all the stickers together and share them equally. How many stickers does each girl get?	
Tom has seven 20p pieces. Scarlett has twelve 5p pieces. How much money do they have in total?	

Heroes Tuition Centre - Homework

Name:_____ Bronze

19th October

$39 + 22$

$3 \overline{)96}$

A school canteen sells sandwiches with different fillings. They are either white bread or brown bread.

This table shows the sandwiches sold on one day.

Filling	White	Brown
Egg	15	7
Ham	8	10
Tuna	20	3
Chicken Tikka	14	14

How many ham sandwiches on white bread were sold?

How many egg sandwiches were sold?

How many brown bread sandwiches were sold?

Which filling was the most popular?

Heroes Tuition Centre - Homework

Name:_____ Bronze

20th October

$6 \times 4 \times 0$

30 metres − 18 metres

m

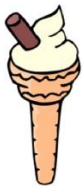

Sinead buys an ice cream for £1.45
She pays with a £2 coin.

How much change should Sinead receive?

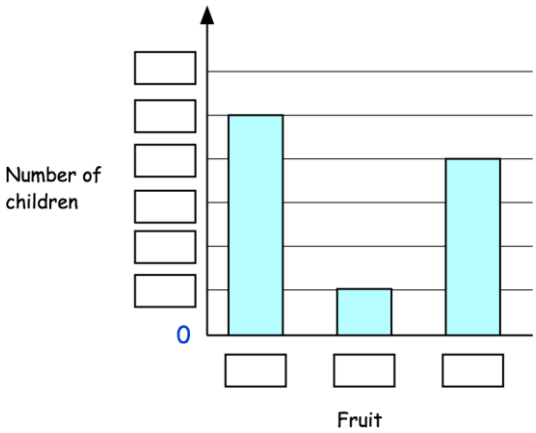

The children in Year 6 each pick one piece of fruit.

Fruit	Number of Children
Apple	5
Orange	20
Pear	25

Fill in all the missing labels

Heroes Tuition Centre - Homework

Name:_____ Bronze

21st October

$15p + 47p$ p	3×7
What is the name of a shape with 8 sides?	
There are 5 pencils in a pack. In a box, there are 30 packs. How many pencils are in a box?	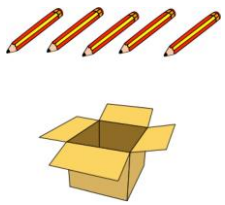
Shade $\frac{3}{4}$ of this shape	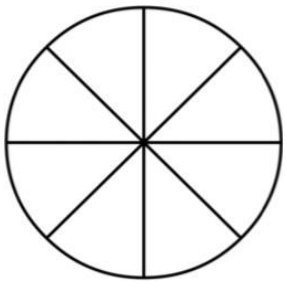

Heroes Tuition Centre - Homework

Name:_____ Bronze

22nd October

0×8	$444 + 8$
5 pens cost £1 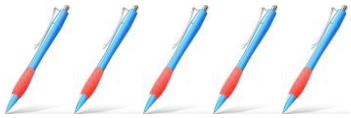 Find the cost of 1 pen	
Find the cost of 9 pens	
Write the number **709** in words	

Heroes Tuition Centre - Homework

Name:_____ Bronze

23rd October

$50 - 37$

$3 \times 8 = 4 \times \square$

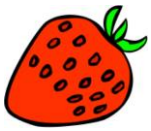

Charlie has **72** strawberries
He eats **55** of them

How many strawberries does he have left?

Write in the two missing numbers

28 35 42 ☐ ☐

Here are some signs.

= > <

Write the correct sign in the box

$20 + 30 \ \square \ 20 \times 3$

Heroes Tuition Centre - Homework

Name:_____ Bronze

24th October

$50 + 100 + 70$

62×3

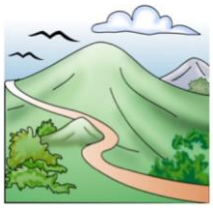

Altmore	538m
Heathmount	551m
Slemish	499m
Donard	542m
Cley Hill	517m

How much taller is Cley Hill than Slemish?

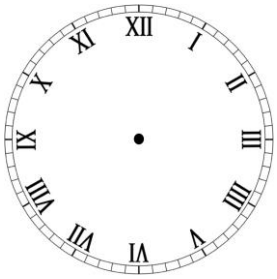

Show the time 4:50pm on the clock

Write down the **value** of the **6** in the number 5267

Heroes Tuition Centre - Homework

Name:_____ Bronze

25th October

$$\begin{array}{r} 5\ 5 \\ +\ 1\ 6 \\ \hline \end{array}$$

$$5\overline{)7\ 0}$$

Draw a pair of parallel lines

Complete the tally chart

Hockey Rugby Cricket Hockey Rugby

Hockey Hockey Football Cricket

Cricket Cricket Cricket Hockey

Sport	Tally	Frequency
Rugby		
Football		
Hockey		
Cricket		

Fill in the missing numbers

$$\begin{array}{r} 7\ \square \\ +\ \square\ 5 \\ \hline 1\ 1\ 8 \end{array}$$

Heroes Tuition Centre - Homework

Name:_____ Bronze

26th October

$32 \div 2$

$80 - 11$

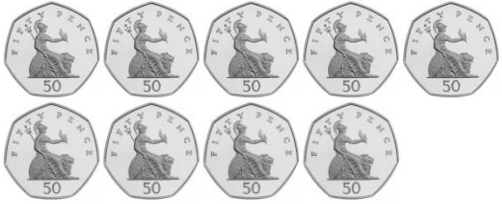

Natalie has 9 **fifty pence pieces**

How much money does Natalie have?

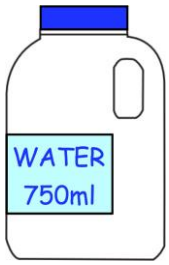

A bottle of water holds 750 millilitres

300 millilitres of water is poured out

How much water is left?

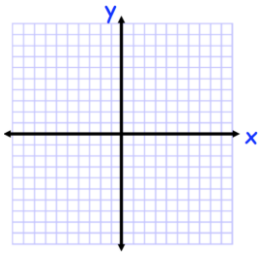

Kirsty say that the x-axis and y-axis are parallel.

Chloe says the x-axis and y-axis are perpendicular.

Who do you agree with?

Heroes Tuition Centre - Homework

Name:_____ Bronze

27th October

$405 - 20$

7×8

The children at Highfield School are collecting money for charity.

Their target is £200

So far they have collected £115

How much **more** money do they need to reach their target?

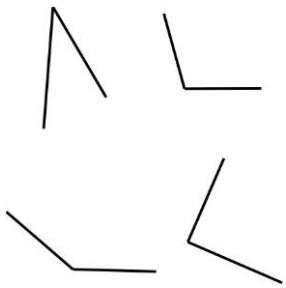

Circle the acute angle

Large coach	53 seats
Minibus	19 seats

A school brings two large coaches and a minibus on a trip.

They are all full.

How many people go on the trip?

Heroes Tuition Centre - Homework

Name:_____ Bronze

28th October

$$\begin{array}{r} 6\ 2 \\ -\ 4\ 6 \\ \hline \end{array}$$

23×4

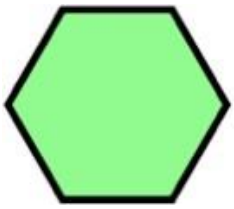

Name this shape

Bread	
Soup	£1.30
Milk	£0.95
Total	£3.50

How much was the bread?

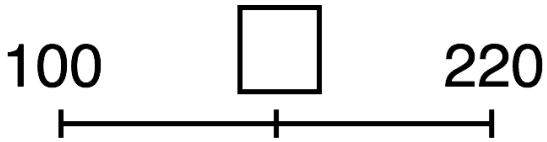

Which number comes halfway between 100 and 220?

Heroes Tuition Centre - Homework

Name:_____ Bronze

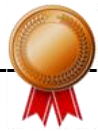

29th October

$32 \div 4$	4×12
Circle the multiples of 6	16 32 22 30 20 24
3 apples cost the same as 1 pineapple One apple costs 35p How much does **one** pineapple cost?	
Name this 3D shape	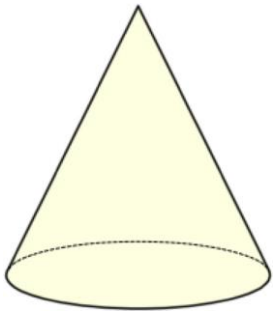

Heroes Tuition Centre - Homework

Name:_____ Bronze

30th October

$701 - 5$

$\frac{1}{4}$ of 48

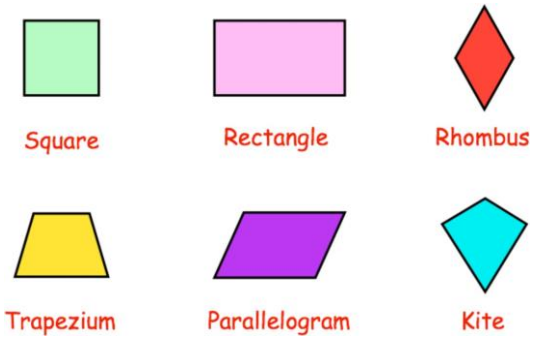

Which shape has no parallel sides?

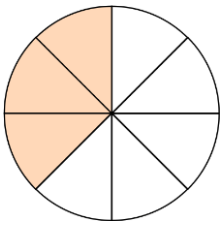

James wants to shade $\frac{5}{8}$ of this shape

Complete the shading.

Chloe wants to buy 3 suitcases.

Two suitcases cost £26 each and the other suitcase costs £15.

What is the total cost of the three suitcases?

Heroes Tuition Centre - Homework

Name:_____ Bronze

31st October

$3 \times 30 = 100 - \square$

$197 + 8$

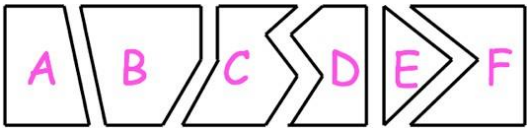

Write the letters of the shapes that are pentagons

The mass of four animals are listed below.

Animal	Masss
Anteater	33 kg
Kangaroo	41 kg
Penguin	14 kg
Turtle	35 kg

Work out the combined mass of the Anteater, Penguin and Turtle.

Ashley says that the Kangaroo is three times heavier than the penguin.

Is Ashley right?